Un plan comme un puzzle

R11

1.

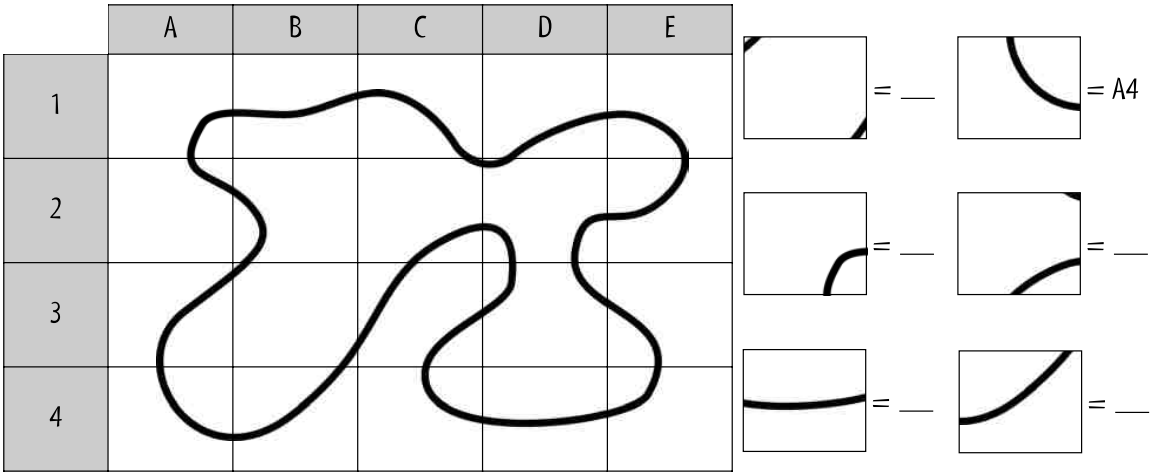

Quelques cases ont été extraites du plan d'une île. Retrouve-les et indique leur référence.

2. Essaie maintenant de retrouver les cases du plan d'une ville.

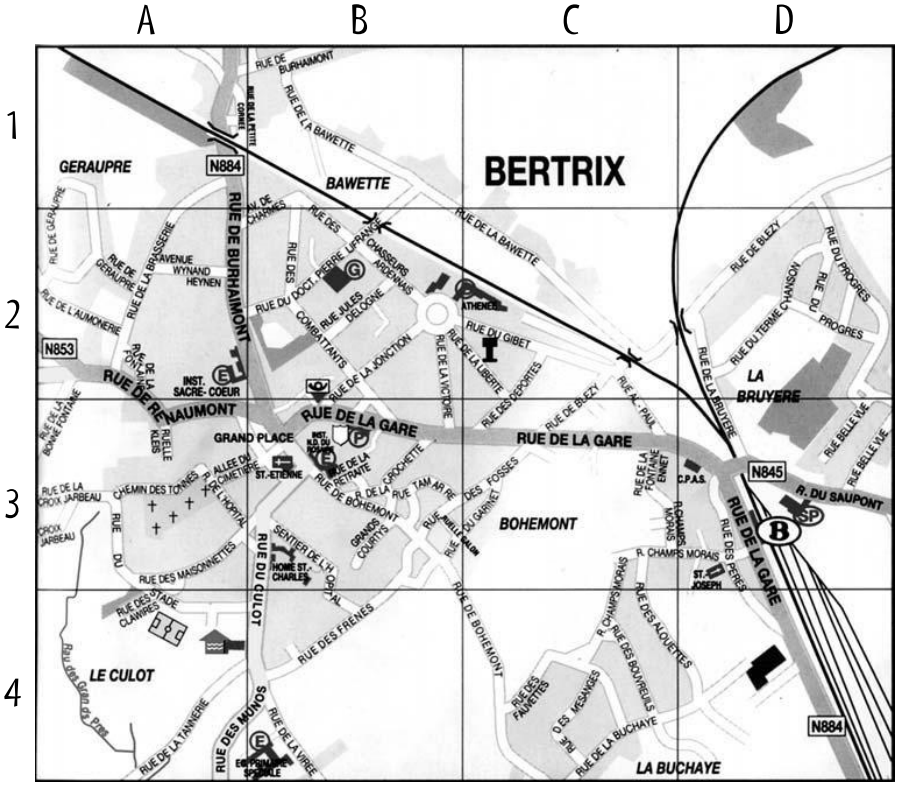

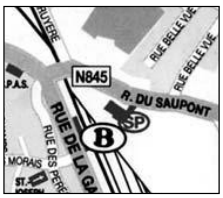

= ___

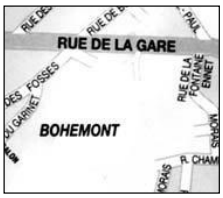

= ___

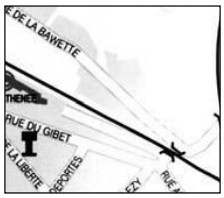

= ___

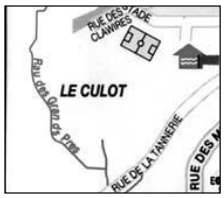

= ___

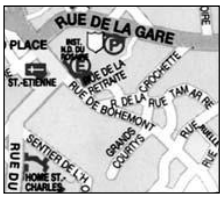

= ___

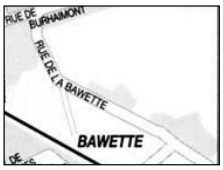

= ___